Regular and Irregular Shapes

Write 'regular' or 'irregular' next to each shape, according to the properties of the shape.

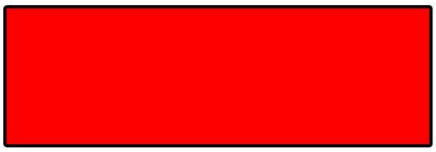

_____

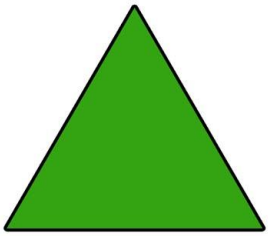

_____

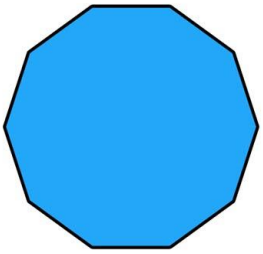

_____

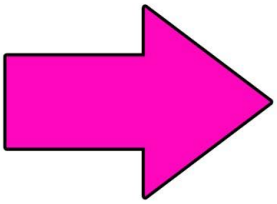

_____

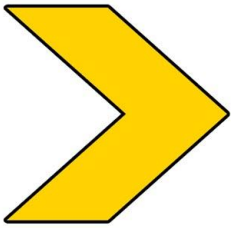

_____

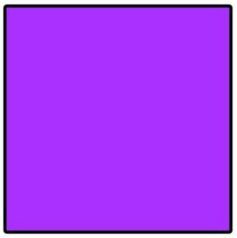

_____

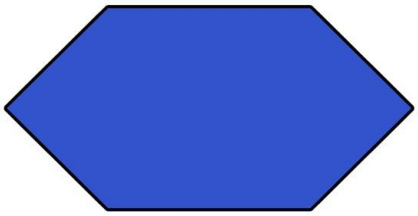

_____

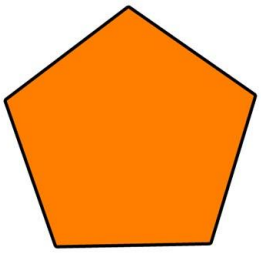

_____

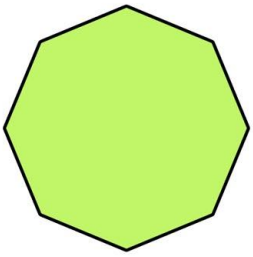

_____

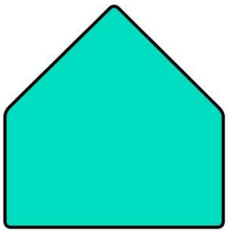

_____

Use mathematical language to explain the difference between regular and irregular shapes.

A regular shape _____

An irregular shape _____

Regular and Irregular Shapes
Answers

Write 'regular' or 'irregular' next to each shape, according to th.e properties of the shape. Use the Other line to identify each shape.

Regular:

Triangle, decagon, square, pentagon, octagon.

Irregular:

Pink arrow, yellow arrow, hexagon (dark blue), pentagon (turquoise), rectangle.

Use mathematical language to explain the difference between regular and irregular shapes.

Regular shapes have sides and angles that are all equal.

Irregular shapes have sides and angles of different measures.